Bal Bharati
PUBLIC SCHOOL
LUDHIANA

Name _____ **Mid Term I, September 2023** **Time Allotted: 2 hours**

Roll No _____ **Class I** **M. Marks: 50**

Date: 19.9.23 **Subject: Maths**

Q1. Do these: **(6)**

a) 14 + 0 = ____

b) 56 + ___ = 57

c) 75 + ____ = 78

d) 50 + 5 = ____

e) 83 + _____ = 22 + 83

f) 24 + 10 = ____

Q2. Read the abacus and write the numeral and its number name: **(2)**

a) T O

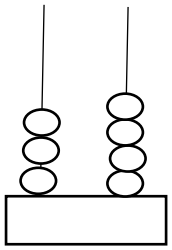

Numeral _____

Number Name _____

Q3. Write True or False: **(5)**

a) Place of 9 is tens, in number 98. _____

b) Numeral of sixty seven is 76. _____

c) Ninth can be written as 9th also. _____

d) 35 is an odd number. _____

e) 54 is more than 40. _____

Q4. Dodging tables: **(4)**

a) 3 X 4 = _____

b) 2 X 5 = _____

c) 3 X 8 = _____

d) 5 X 3 = _____

Q5. Put sign >, < or = **(4)**

a) 20 + 4 ☐ 22 + 2

b) 34 + 3 ☐ 30 + 10

c) 46 + 4 ☐ 35 + 5

d) 15 + 0 ☐ 61 + 6

Q6.

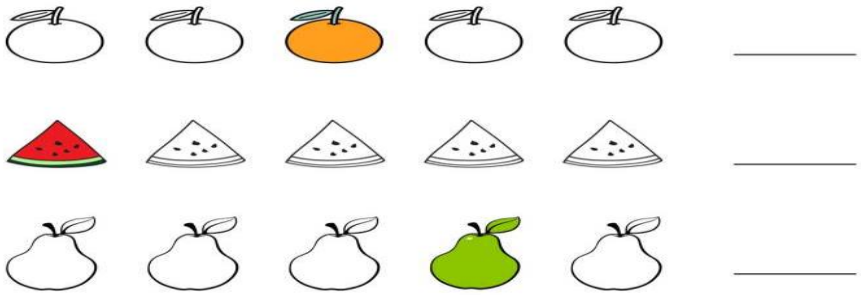

Write the Ordinal number indicated by the coloured object: **(3)**

Q7. Identify the numbers as Odd or Even: **(2)**

a) 54 - _____ b) 63 - _____ c) 88 - _____ d) 49 - _____

Q8. Match the following: **(4)**

a) 5 x 7	46
b) Even number	3rd
c) Thirty nine	35
d) Third	39

Q9. Write the place and place value of underlined digits: **(2)**

	Place	**Place Value**
a) **<u>6</u>** 7	_____	_____
b) 4 **<u>3</u>**	_____	_____

Q10. Circle the correct answer: **(4)**

a) **5** tens **3** ones	-	35	53	50
b) The sum of **97** and **0**	-	97	00	79
c) The number just before **267**	-	268	266	270
d) Place value of **6** in **96**	-	06	60	90

Q11. Write place value of the digits in the following numbers: **(1)**

a) T O

3 5

_____

_____

Q12. Add and write number name of the answer: **(3)**

a)
	T	O
	4	3
+	1	5

_____

b)
	T	O
	2	6
+	5	0

_____

Q13. Write serial counting: **(1)**

181									190

Q14. Word problem sums: **(4)**

a) There are **46** pink flower and **33** red flowers in a garden. How many total flowers are there in the garden?

Sol:_____

_____

_____

b) **72** birds were eating grains. **14** more joined them. How many birds are there now ?

Sol: _____

_____

_____

Q15: Write the even numbers between 41 to 49. **(1)**

_____ _____ _____ _____.

Q16: Write the odd numbers between 62 to 70. **(1)**

_____ _____ _____ _____.

Q17. Fill in the blanks using ordinal numbers: **(3)**

a) H is the _____letter of English alphabets.

b) In the word GOD , the letter D is at _____position.

c) Breakfast is the _____ meal of the day.

Bal Bharati
PUBLIC SCHOOL
LUDHIANA

Name _____ **Mid Term I, September 2023** **Time Allotted: 2 hours**

Roll No _____ **Class I** **M. Marks: 50**

Date: 19.9.23 **Subject: Maths**

Q1. Do these: **(6)**

a) 1 4 + 0 = 14

b) 5 6 + 1 = 5 7

c) 7 5 + 3 = 7 8

d) 5 0 + 5 = 55

e) 8 3 + 22 = 2 2 + 8 3

f) 2 4 + 1 0 = 34

Q2. Read the abacus and write the numeral and its number name: **(2)**

a) T O

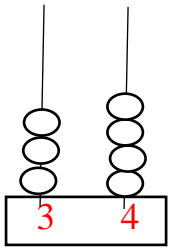

Numeral: 34

Number Name: Thirty four

Q3. Write True or False: **(5)**

a) Place of 9 is tens, in number 98. T

b) Numeral of sixty seven is 76. F

c) Ninth can be written as 9th also. T

d) 35 is an odd number. T

e) 54 is more than 40. T

Q4. Dodging tables: **(4)**

a) 3 X 4 = 12

b) 2 X 5 = 10

c) 3 X 8 = 24

d) 5 X 3 = 15

Q5. Put sign >, < or = **(4)**

a) 20 + 4 [=] 22 + 2

b) 34 + 3 [<] 30 + 10

c) 46 + 4 [>] 35 + 5

d) 15 + 0 [<] 61 + 6

Q6.

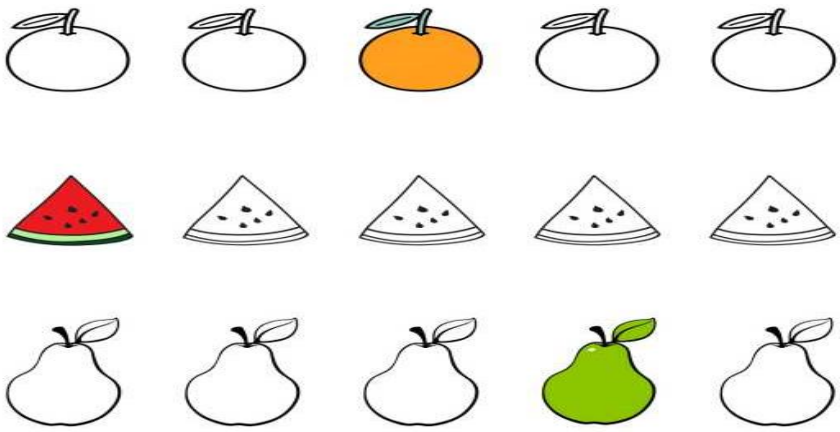

Write the Ordinal number indicated by the coloured object: **(3)**

3rd / Third

1st / First

4th / Fourth

Q7. Identify the numbers as Odd or Even: **(2)**

a) 54 – Even b) 63 - Odd c) 88 - Even d) 49- Odd

Q8. Match the following: **(4)**

a) 5 x 7	46
b) Even number	3rd
c) Thirty nine	35
d) Third	39

Q9. Write the place and place value of underlined digits: **(2)**

		Place	Place Value
a)	**6** 7	Tens	60
b)	4 **3**	Ones	3

Q10. Circle the correct answer: **(4)**

a) 5 tens 3 ones	35	(53)	50
b) The sum of 97 and 0	(97)	00	79
c) The number just before 267	268	(266)	270
d) Place value of 6 in number 96	(06)	60	90

Q11. Write place value of the digits in the following numbers: **(1)**

a) T O

3 5

5

3 0

Q12. Add and write number name of the answer: **(3)**

a)

	T	O
	4	3
+	1	5
	5	**8**

Fifty eight

b)

	T	O
	2	6
+	4	0
	6	**6**

Sixty six

Q13. Write serial counting: **(1)**

181	182	183	184	185	186	187	188	189	190

Q14. Word problem sums: **(4)**

a) 72 birds were eating grains. 14 more joined them. How many total birds are there now?

Sol: Birds eating grains = 7 2

More joined them = + 1 4

Total birds = 8 6

b) There are 46 pink flower and 33 red flowers in a garden. How many total flowers are there in the garden?

Sol: Pink flowers = 4 6

Red flowers = + 3 3

Total flowers = 7 9

Q15. Write the even numbers between 41 to 49 .

42 44 46 48

Q16. Write the odd numbers between 62 to 70.

63 65 67 69

Q17. Fill in the blanks using ordinal numbers.

a) H is the Eighth/ 8th letter of English alphabets.

b) In the word GOD, the letter D is at Third / 3rd position.

c) Breakfast is the First / 1st meal of the day.

==========